COLÉGIO ACADEMOS

EDUCAÇÃO INFANTIL

SALA ◯

CASA ◯

Colégio: _____

Infantil V – Professora: _____Turno: Manhã/ Tarde Data: ____/____/____

Aluno(a): _____

ATIVIDADE DE MATEMÁTICA

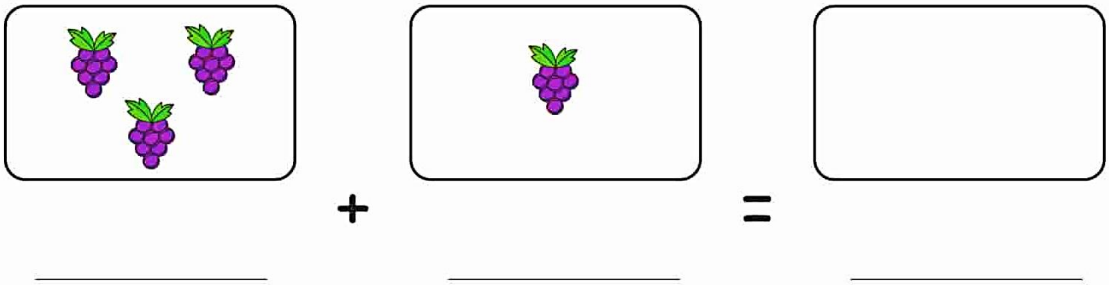

- RESOLVA AS ADIÇÕES:

\+ =

_____ _____ _____

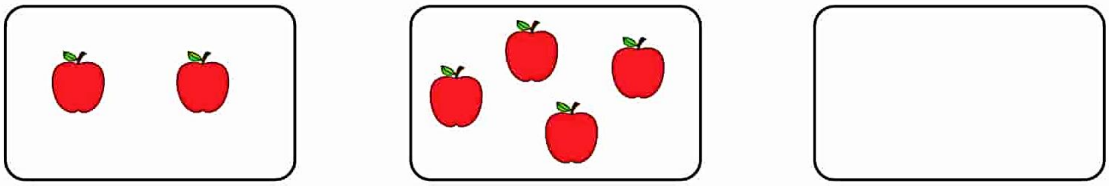

\+ =

_____ _____ _____

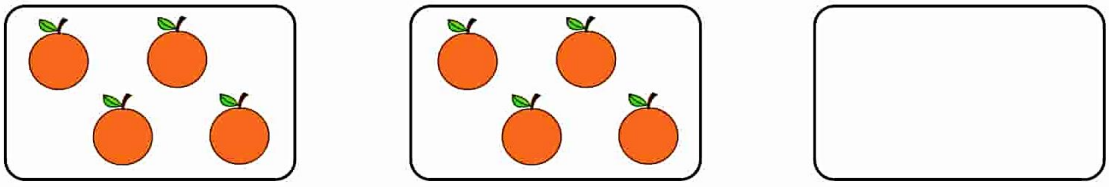

\+ =

_____ _____ _____

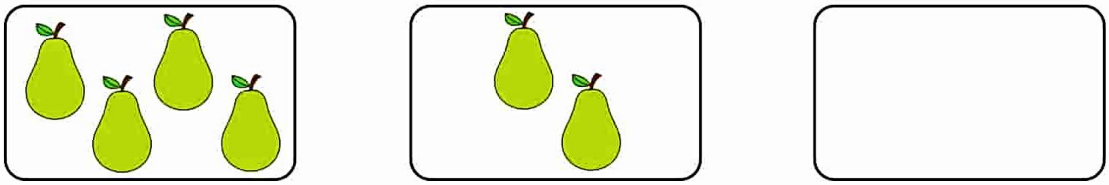

\+ =

_____ _____ _____